easytvet.com

1704/204
BUILDING SERVICES, JOINERY
AND CONSTRUCTION MATERIALS II
June/July 2017
Time: 3 hours

15 AUG 2017

THE KENYA NATIONAL EXAMINATIONS COUNCIL

CRAFT CERTIFICATE IN BUILDING TECHNOLOGY

MODULE II

BUILDING SERVICES, JOINERY AND CONSTRUCTION MATERIALS II

3 hours

INSTRUCTIONS TO CANDIDATES

You should have the following for this examination:
Answer booklet;
Drawing instruments;
Scientific calculator.
*This paper consists of **EIGHT** questions in **THREE** sections **A, B** and **C**.*
*Answer **FIVE** questions choosing **TWO** questions from section **A**, **TWO** questions from section **B** and **ONE** question from section **C**.*
All questions carry equal marks.
Maximum marks for each part of a question are indicated.
Candidates should answer the questions in English.

This paper consists of 4 printed pages.

Candidates should check the question paper to ascertain that all the pages are printed as indicated and that no questions are missing.

© 2017 The Kenya National Examinations Council

easytvet.com

SECTION A: BUILDING SERVICES

*Answer **TWO** questions from this section.*

1. (a) (i) State **six** reasons for design of water supply installations. (10 marks)

(ii) Sketch and label a direct cold water supply system.

(b)

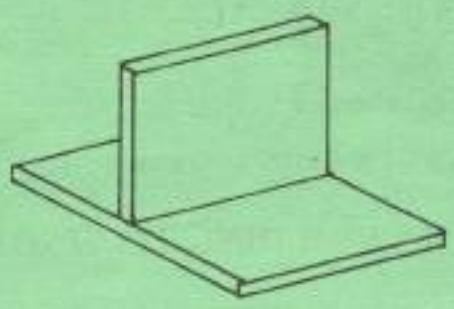

Figure 1

Two metals are to be joined as shown in **figure 1**.

Outline **two** methods of carrying out the task. (4 marks)

(c) With the aid of sketches, explain **two** oxyacetylene flame conditions. (6 marks)

2. (a) (i) Define ventilation.

(ii) State **six** reasons for ventilation.

(iii) Explain **two** forms of natural ventilation. (11 marks)

(b) (i) State **three** advantages of gas supply to a house.

(ii) Outline **two** precautions observed during gas pipe work installation. (5 marks)

(c) Outline the gas installation test procedure. (4 marks)

3. (a) (i) Sketch and name **six** electrical symbols.

(ii) Outline **two** electrical hand tools. (7 marks)

(b) (i) Define a manhole.

(ii) Sketch and label a section through a manhole 3 m deep. (7 marks)

(c) Highlight **four** classes of fire and state an extinguishing agent in each case. (6 marks)

15 AUG 2017

easytvet.com

SECTION B: JOINERY

*Answer **TWO** questions from this section.*

4. (a) Outline the procedure of surface preparation to receive varnish. (6 marks)

(b) Explain **two** classifications of timber defects. (6 marks)

(c) (i) With the aid of labelled sketches, show **two** methods of nogging partitions.

(ii) Name **two** joints that may be used for a partition at each of the following positions.

(I) between door head and post;

(II) between post and cill. (8 marks)

5. (a) With the aid of sketches, explain **three** classifications of joints for joinery works. (6 marks)

(b) Outline the procedure of preparing timber for furniture making. (6 marks)

(c) With the aid of a sketch, define **four** parts of a timber stair. (8 marks)

6. (a) Sketch and label a framed, ledged braced and battened door. (5 marks)

(b) Sketch and label an elevation of a storm proof casement window. (5 marks)

(c)

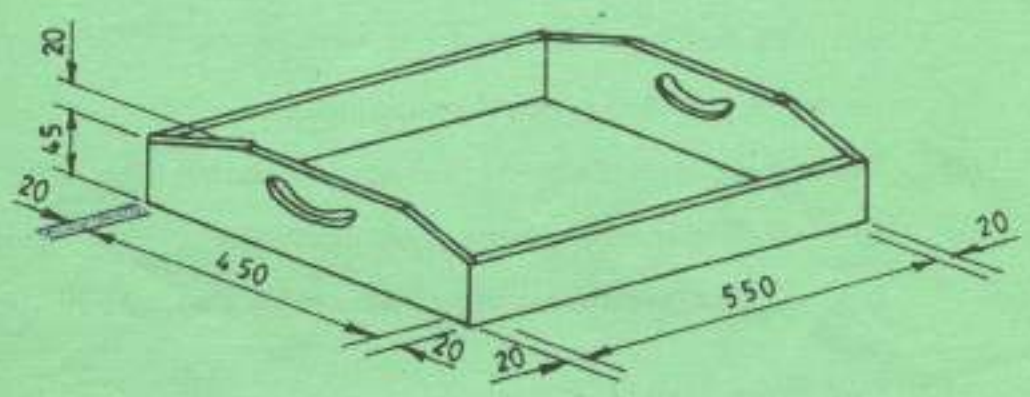

Figure 2

Figure 2 shows a pictorial view of a serving tray with internal dimensions of 450 mm x 550 mm.

easytvet.com

Using the data given in **table 1**, determine the unit cost of the tray. (10 marks)

Table 1

Size mm	Description	Unit	Cost
75 x 25	Cypress	M	45
50 x 25	Cypress	M	38
4800 x 2400	Plywood	Block	640
50 g	PVA glue	Piece	100
100 g	Clear varnish	Piece	140
2 No.	Glass paper No. 1	Piece	8
100 g	Emyll cloth	1 Kg	160

SECTION C: CONSTRUCTION MATERIALS II

*Answer **ONE** question from this section.*

7. (a) (i) State **four** properties of plastics.

(ii) Outline each of the following methods of manufacturing plastics:

(I) injection moulding;
(II) extrusion moulding. (6 marks)

(b) Explain each of the following methods of manufacturing glass:

(i) shaping;

(ii) flat drawing. (4 marks)

(c) Outline the procedure of manufacturing linoleum. (5 marks)

(d) Outline **two** classes of adhesives and state **one** example in each case. (5 marks)

8. (a) (i) Distinguish emulsion paint from water paint.

(ii) Outline the procedure of painting a newly plastered wall using a brush. (10 marks)

(b) Explain **two** forms of bitumen. (4 marks)

(c) Explain **three** methods of applying a sealant. (6 marks)

THIS IS THE LAST PRINTED PAGE.

15 AUG 2017